MATHEMATICS

KEY STAGE 2 2004

TEST A

LEVELS 3–5

CALCULATOR NOT ALLOWED

PAGE	MARKS
5	
7	
9	
11	
13	
15	
17	
19	
TOTAL	

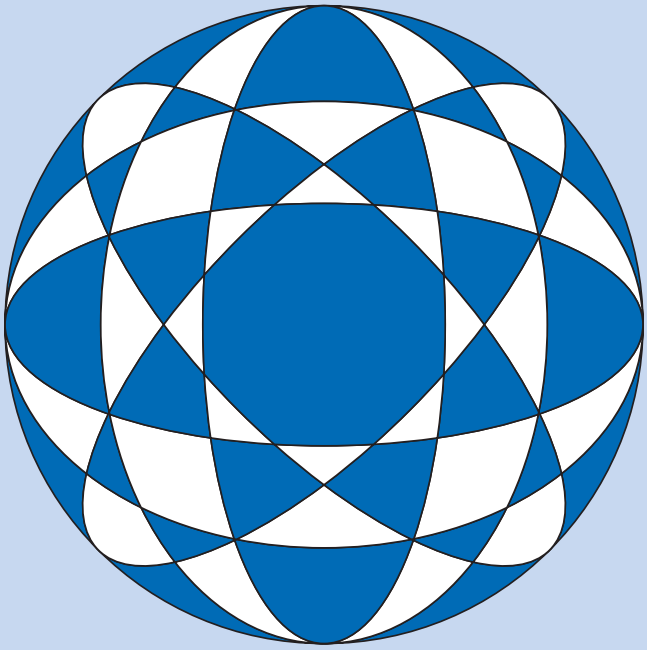

First Name

Last Name

School

Sourced from SATs-Papers.co.uk https://www.SATs-Papers.co.uk

Sourced from SATs-Papers.co.uk https://www.SATs-Papers.co.uk

Instructions

You **may not** use a calculator to answer any questions in this test.

Work as quickly and as carefully as you can.

You have **45 minutes** for this test.

If you cannot do one of the questions, **go on to the next one**.
You can come back to it later, if you have time.

If you finish before the end, **go back and check your work**.

Follow the instructions for each question carefully.

This shows where you need to put the answer.

If you need to do working out, you can use any space on a page.

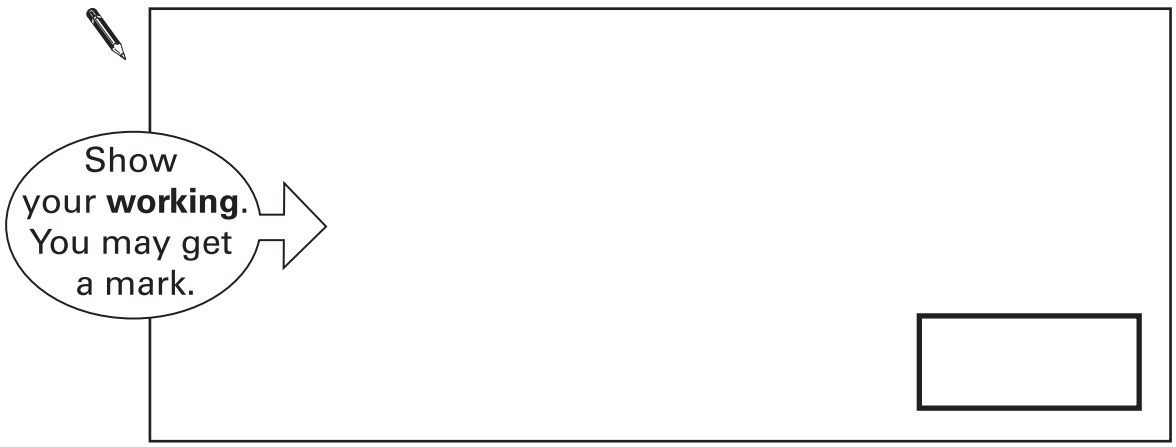

Some questions have an answer box like this:

For these questions you may get a mark for showing your working.

1 Write in the missing numbers.

☐ + 85 = 200

4 × ☐ = 120

120 – 51 = ☐

1a
1 mark

1b
1 mark

1c
1 mark

2

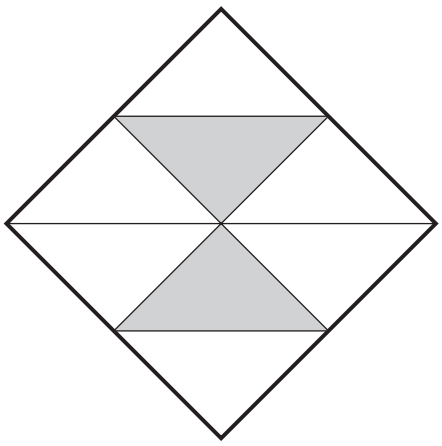

Here is a square.

What fraction of the square is shaded?

☐

2
1 mark

3

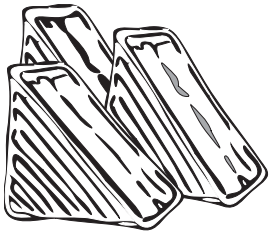

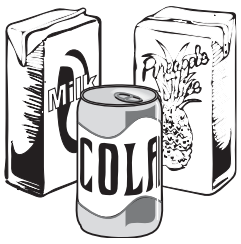

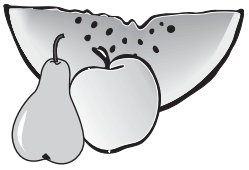

These are the prices of sandwiches, drinks and fruit.

Sandwiches		Drinks		Fruit	
cheese	£1.45	milk	55p	apple	15p
tuna	£1.70	cola	45p	pear	20p
salad	£1.20	juice	65p	melon	25p

Shereen buys a **tuna** sandwich, **milk** and a **pear**.

How much does she pay?

3a

1 mark

Mike has 80p to spend on a **fruit** and a **drink**.

What **two** things can he buy for exactly **80p**?

. . . . . and . . . . . .

3b

1 mark

Total out of 6

4

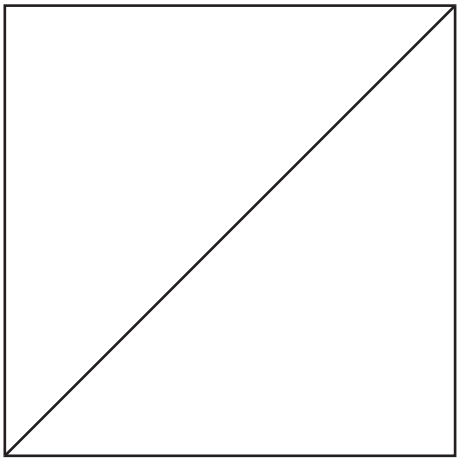

Measure accurately the length of the **diagonal** of this square.

Give your answer in **centimetres**.

cm

4

1 mark

5

Use **each** number card **once** to make the answer to each calculation an **even** number.

3 4 5

5 × ☐

12 ÷ ☐

9 + ☐

5i

5ii

2 marks

6

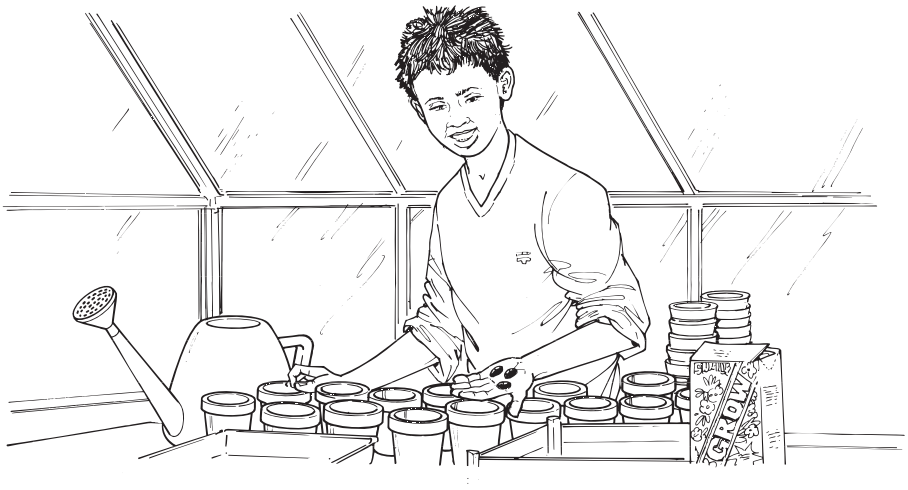

Alan has **45 beans**.

He plants **3 beans** in each of his pots.

How many pots does he need?

pots

6a

1 mark

Leila puts **4 seeds** in each of her pots.

She uses **6 pots** and has **1 seed** left over.

How many seeds did she start with?

6b

1 mark

Total out of 5

7

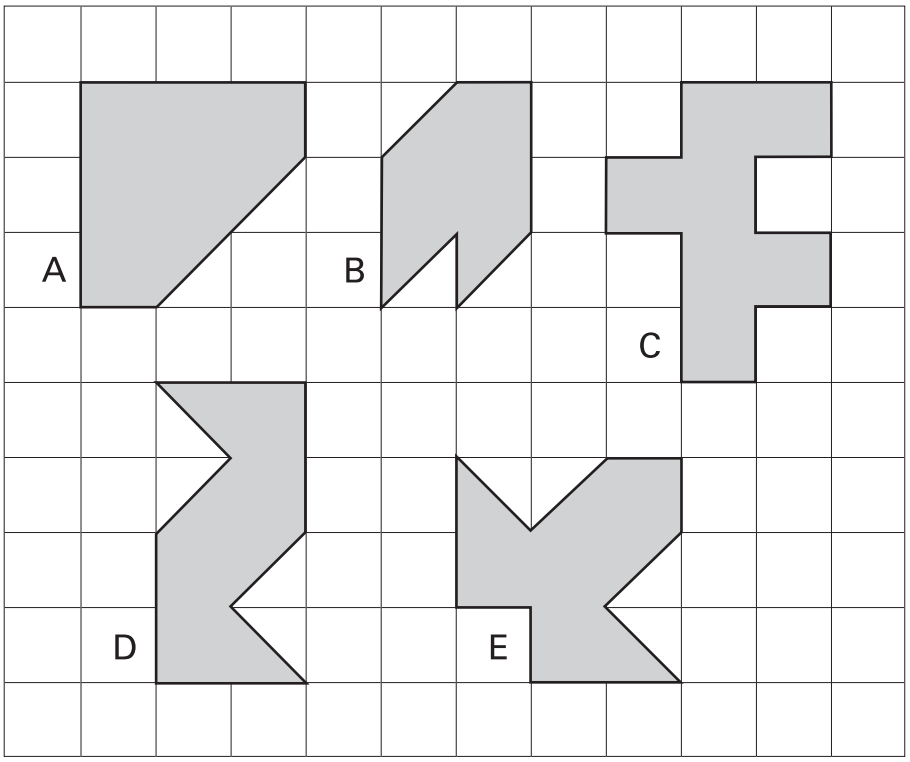

Here are five shapes on a square grid.

Write the letters of the **two** shapes which have a line of symmetry.

. . . . . and . . . . . .

7i

7ii

2 marks

8 Calculate **13.6 – 2.8**

8

1 mark

9

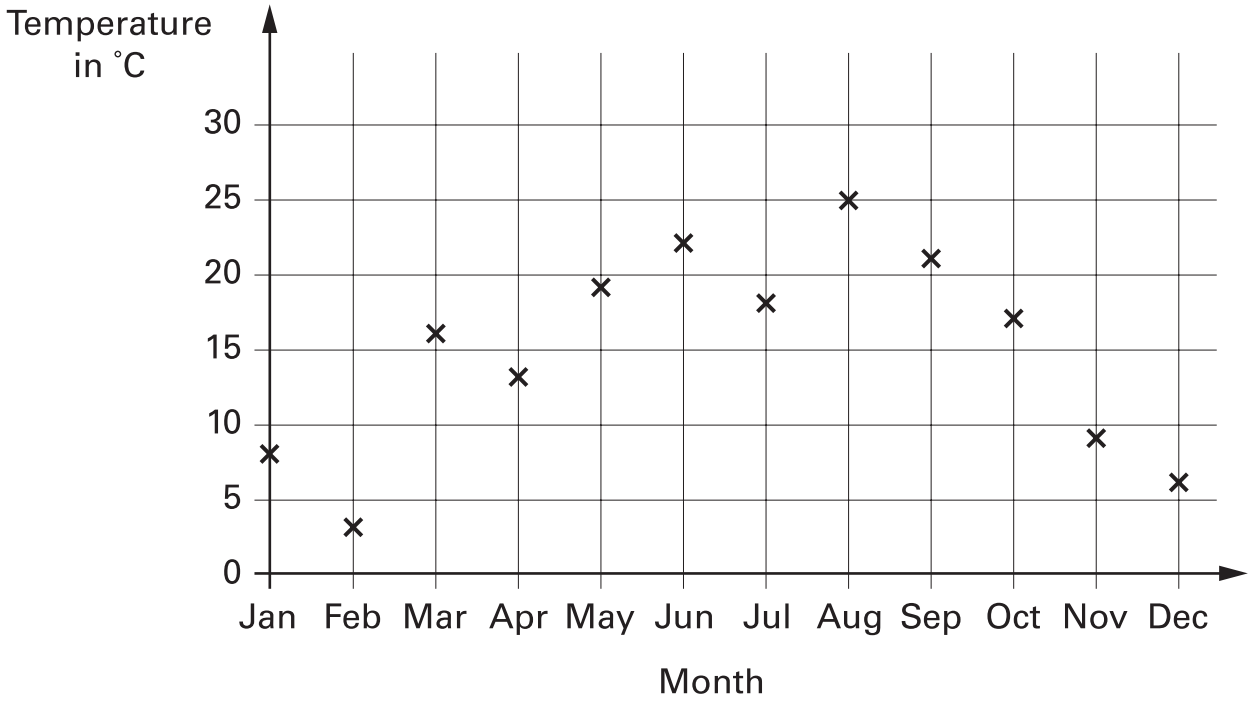

Abbie takes the temperature outside at midday on the first day of each month.

The graph shows her results from January to December.

How many months on the graph show a temperature **between 10°C and 20°C**?

9a

1 mark

Find the difference in temperature shown on the graph between **July** and **August**.

degrees

9b

1 mark

Total out of 5

10

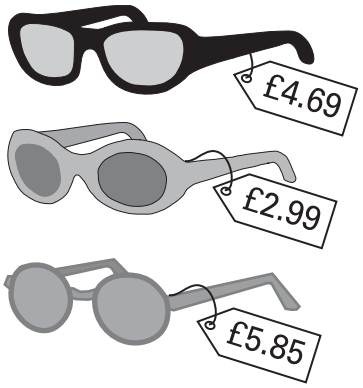

A shop sells three types of sunglasses.

What is the **difference** in price between the **most** expensive and **least** expensive sunglasses?

£

10a

1 mark

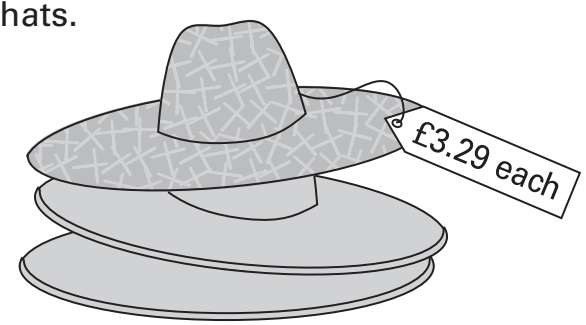

The shop also sells sun hats.

Ryan buys the **£4.69 sunglasses** and a **sun hat**.

How much change does he get from **£10**?

Show your **working**. You may get a mark.

10bi

10bii

2 marks

11

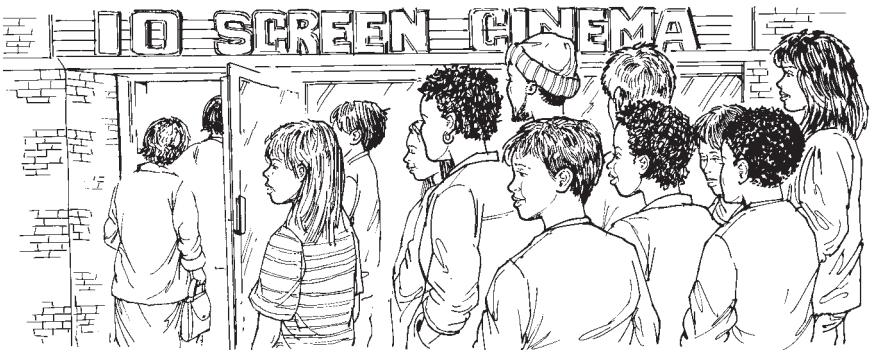

A film starts at 6:45pm.

It lasts 2 hours and 35 minutes.

What time will the film finish?

	pm

11

1 mark

12 Here is a sorting diagram for numbers.

Write a number **less than 100** in each space.

	even	**not** even
a square number		
not a square number		

12i

12ii

2 marks

Total out of 6

13 This is a drawing of a pentagonal prism.

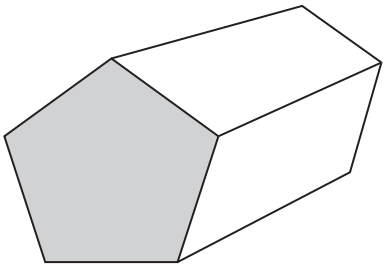

Tick (✓) the one shape that is a net for the pentagonal prism.

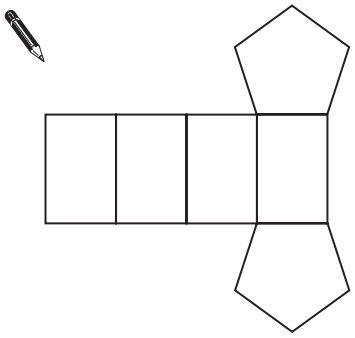

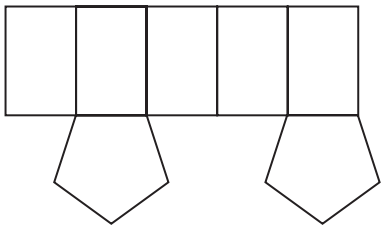

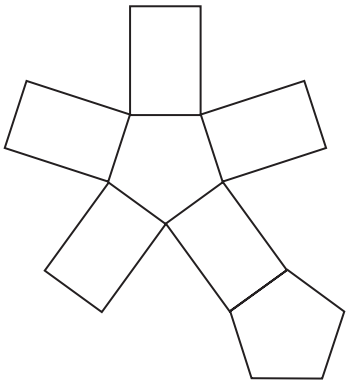

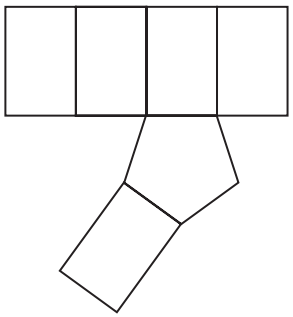

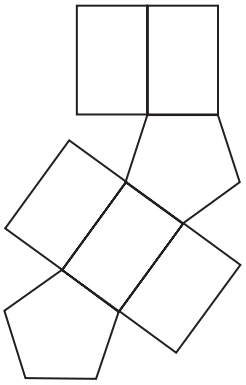

13

1 mark

14 Write in the missing numbers in this multiplication grid.

×	5	☐	☐
4	20	36	32
☐	35	63	56
☐	30	54	48

14i

14ii

2 marks

15

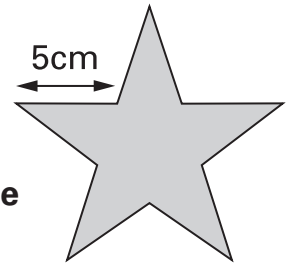

Millie has some star-shaped tiles.

Each edge of a tile is 5 centimetres long.

Not actual size

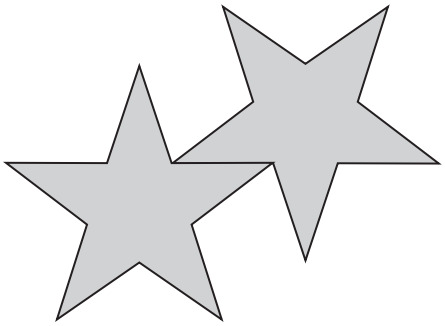

She puts two tiles together to make this shape.

Work out the perimeter of Millie's shape.

☐ **cm**

15

1 mark

Total out of 4

16

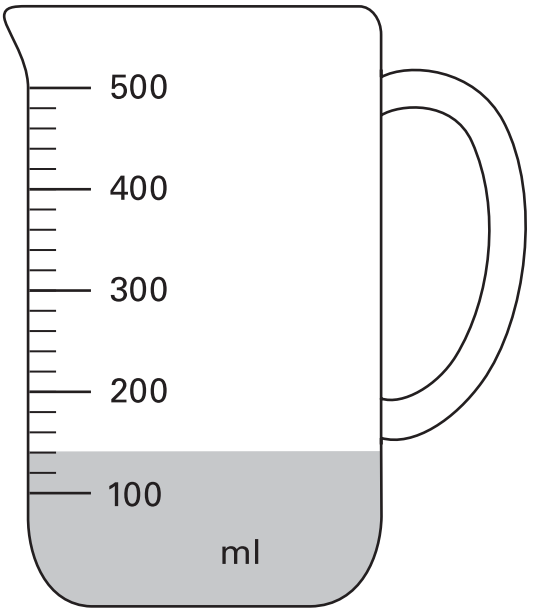

Mr Khan makes a blackcurrant drink for a party.

He pours blackcurrant squash into a jug.

How much water must he add to make **500 millilitres** of drink?

ml

16

1 mark

17 Calculate **31.6 × 7**

17

1 mark

18

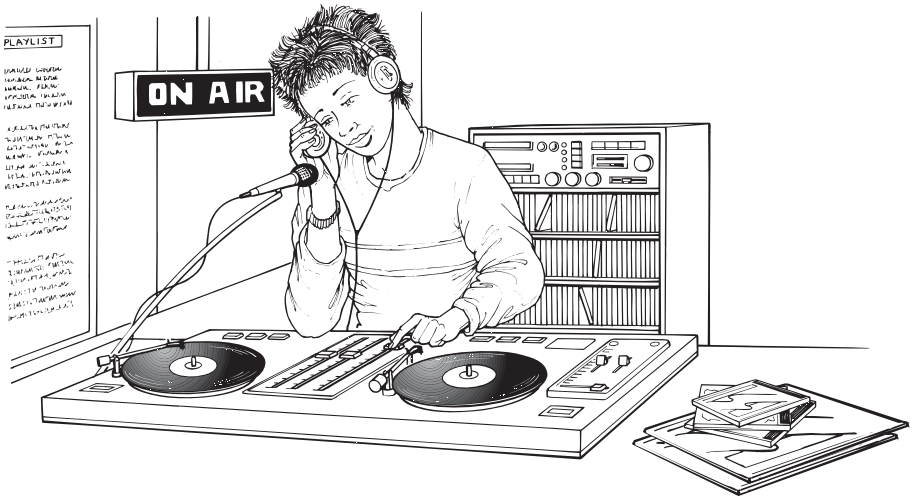

Mari is the presenter of a weekly radio show.

She always plays **five** new songs
for every **two** old songs.

Last week she played 15 **new** songs.

How many songs did she play **altogether**?

Show your **working**. You may get a mark.

18i

18ii

2 marks

Total out of 4

19 Julie says,

'I added three odd numbers and my answer was 50'

Explain why Julie cannot be correct.

.....

.....

.....

19

1 mark

20

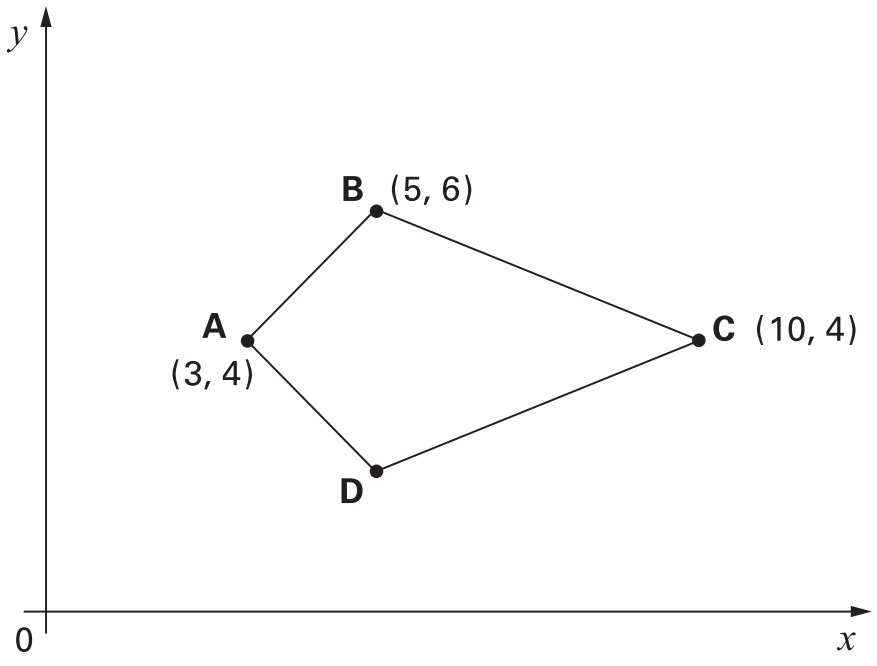

Here is a kite.

Write the coordinates of point **D**.

(,)

20

1 mark

21 Calculate **900 ÷ (45 × 4)**

21

1 mark

22

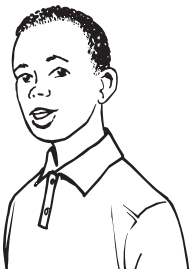

Liam thinks of a number.

He **multiplies the number by 5** and then **subtracts 60** from the result.

His answer equals the number he started with.

What was the number Liam started with?

Show your **working**. You may get a mark.

22i

22ii

2 marks

Total out of 5

23

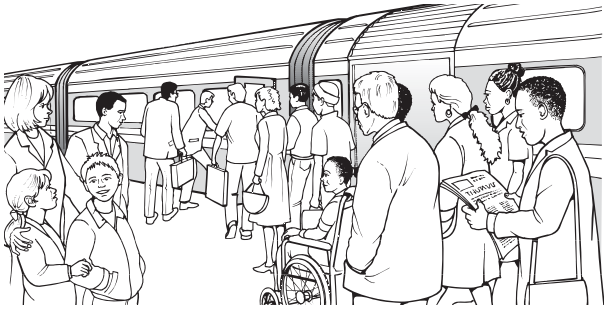

Here is a part of a train timetable.

Edinburgh	–	09:35	–	–	13:35	–	–
Glasgow	09:15	–	11:15	13:15	–	13:45	15:15
Stirling	09:57	–	11:57	13:57	–	14:29	15:57
Perth	10:34	10:51	12:34	14:34	14:50	15:15	16:35
Inverness	–	13:10	–	–	17:05	–	–

How long does the first train from Edinburgh take to travel to Inverness?

23a

1 mark

Ellen is at Glasgow station at 1:30pm.

She wants to travel to Perth.

She catches the next train.

At what time will she arrive in Perth?

23b

1 mark

24 Calculate **5%** of **£3600**

£

24

1 mark

25

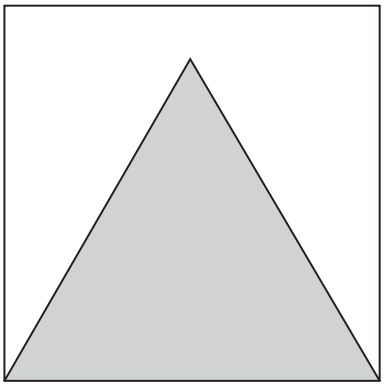

Here is an equilateral triangle inside a square.

Not actual size

The perimeter of the triangle is 48 centimetres.

What is the perimeter of the **square**?

Show your **working**. You may get a mark.

cm

25i

25ii

2 marks

Total out of 5

© Qualifications and Curriculum Authority 2004

QCA key stage 2 team, 83 Piccadilly, London W1J 8QA

Order refs:
QCA/04/1253 (pupil pack)
QCA/04/1252 (mark schemes pack)

Sourced from SATs-Papers.co.uk https://www.SATs-Papers.co.uk

259803